たしざんプリント

なまえ

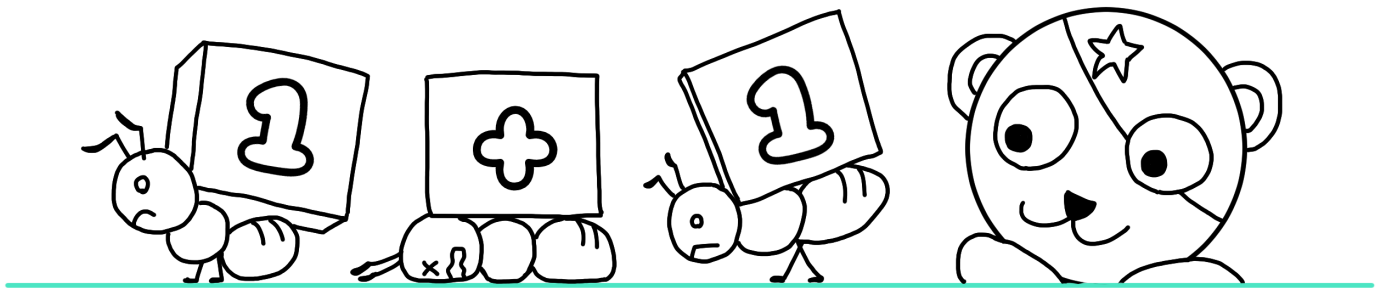

8 ＋ 1 ＝ □

8 ＋ 2 ＝ □

9 ＋ 0 ＝ □

9 ＋ 1 ＝ □

10 ＋ 0 ＝ □

のうてんKIDS
https://noutorekids.net