たしざんプリント

なまえ

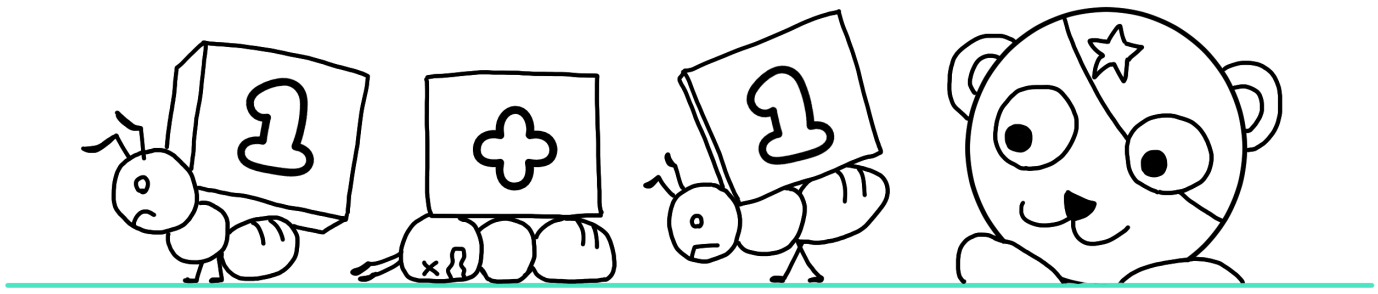

7 ＋ 0 ＝ □

7 ＋ 1 ＝ □

7 ＋ 2 ＝ □

7 ＋ 3 ＝ □

8 ＋ 0 ＝ □

のうてんKIDS
https://noutorekids.net